CHRISTMAS SQUARE ADDING PUZZLE

Each picture below has a value shown in the boxes below.

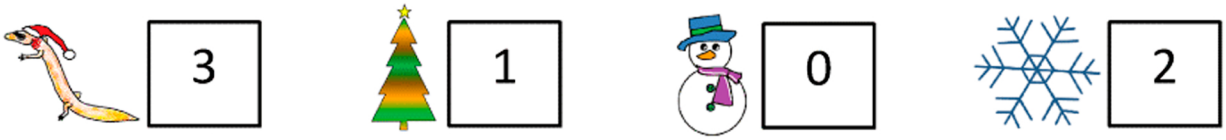

Work out the total of each horizontal and vertical line of the puzzle.

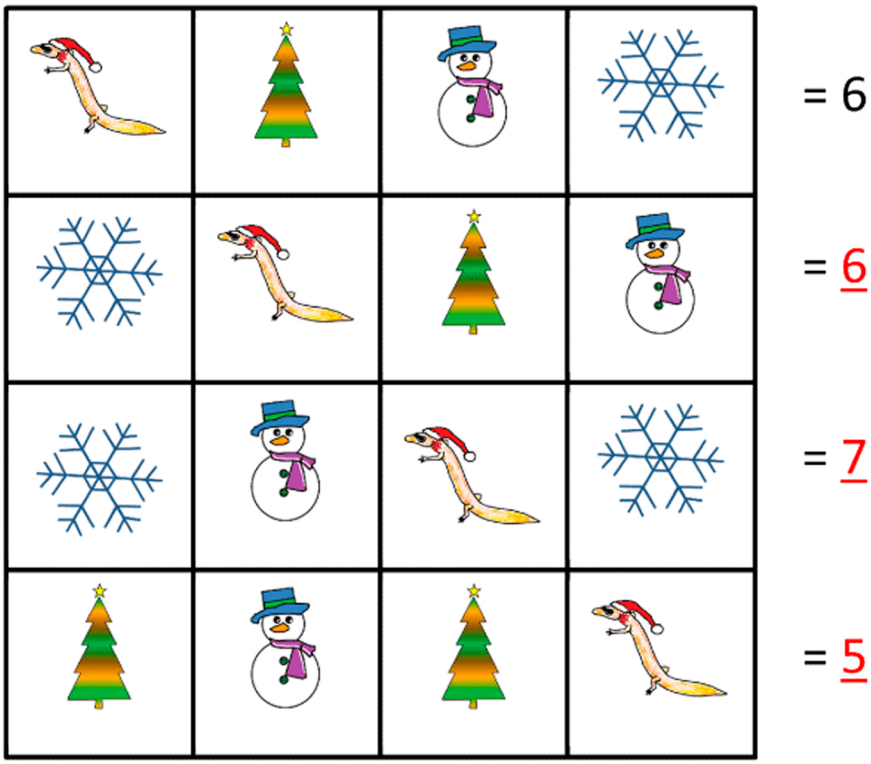

= 6

= 6

= 7

= 5

= 8 = 4 = 5 = 7

© 2022 Math-Learner.com